Name: _____ Learning Mentor Group: _____

Teacher's Name: _____ Class: _____

Discovery Faculty
Extended Learning Project

Geography Year 7

Booklet 2 Tenbury Wells

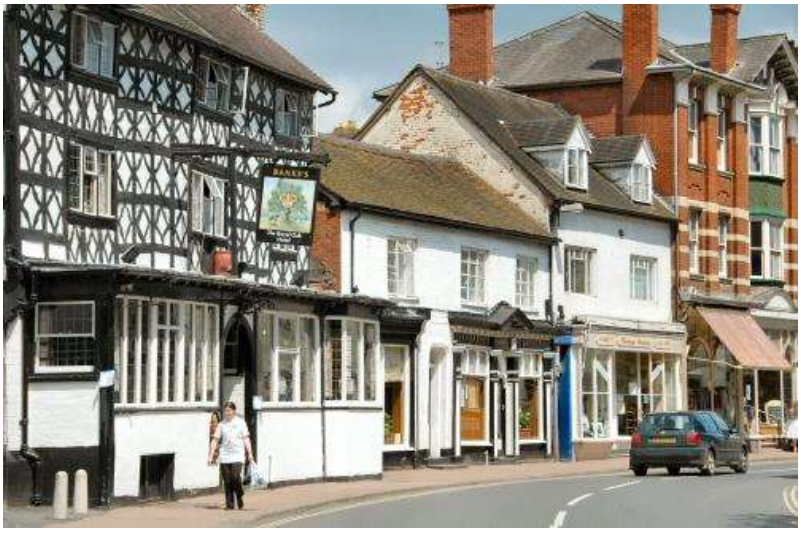

Task number	Homework due date
1	
2	
3	
4	
5	

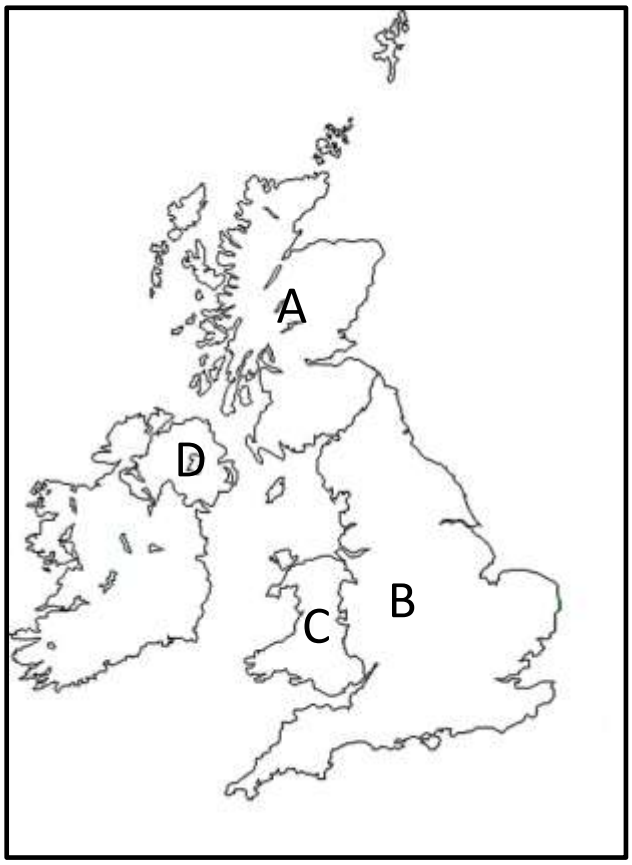

Task

The map on the left shows the regions of the United Kingdom, labelled A, B, C and D. Which is **England, Scotland, Wales, Northern Ireland**?

A = _____

B = _____

C = _____

D = _____

Draw an arrow to label the approximate position of Tenbury Wells within the United Kingdom.

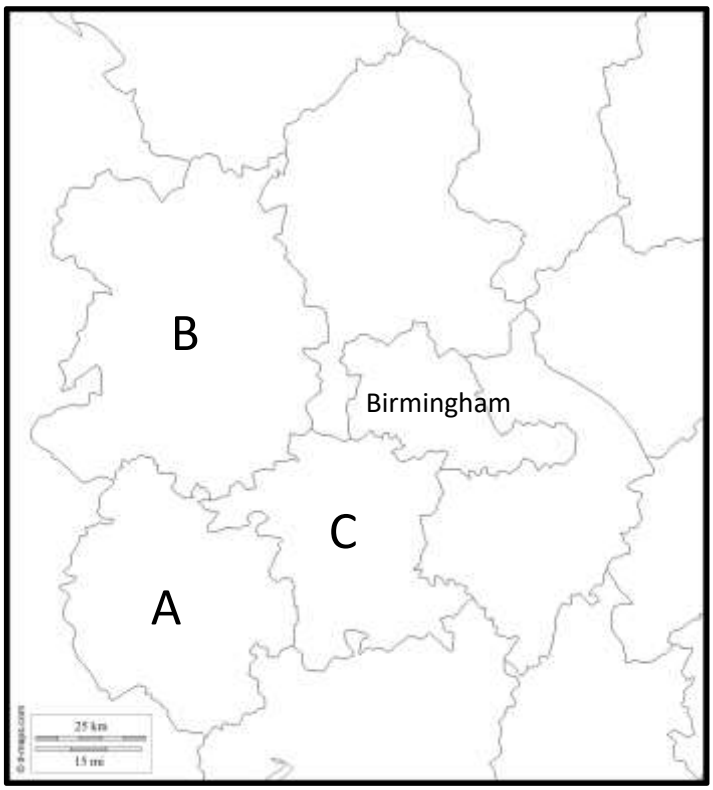

The map on the right shows the counties of the West Midlands, labelled A, B and C.
Which is **Worcestershire, Herefordshire and Shropshire**?

A = _____

B = _____

C = _____

Draw an arrow to label the approximate position of Tenbury Wells within the West Midlands.

Task 2

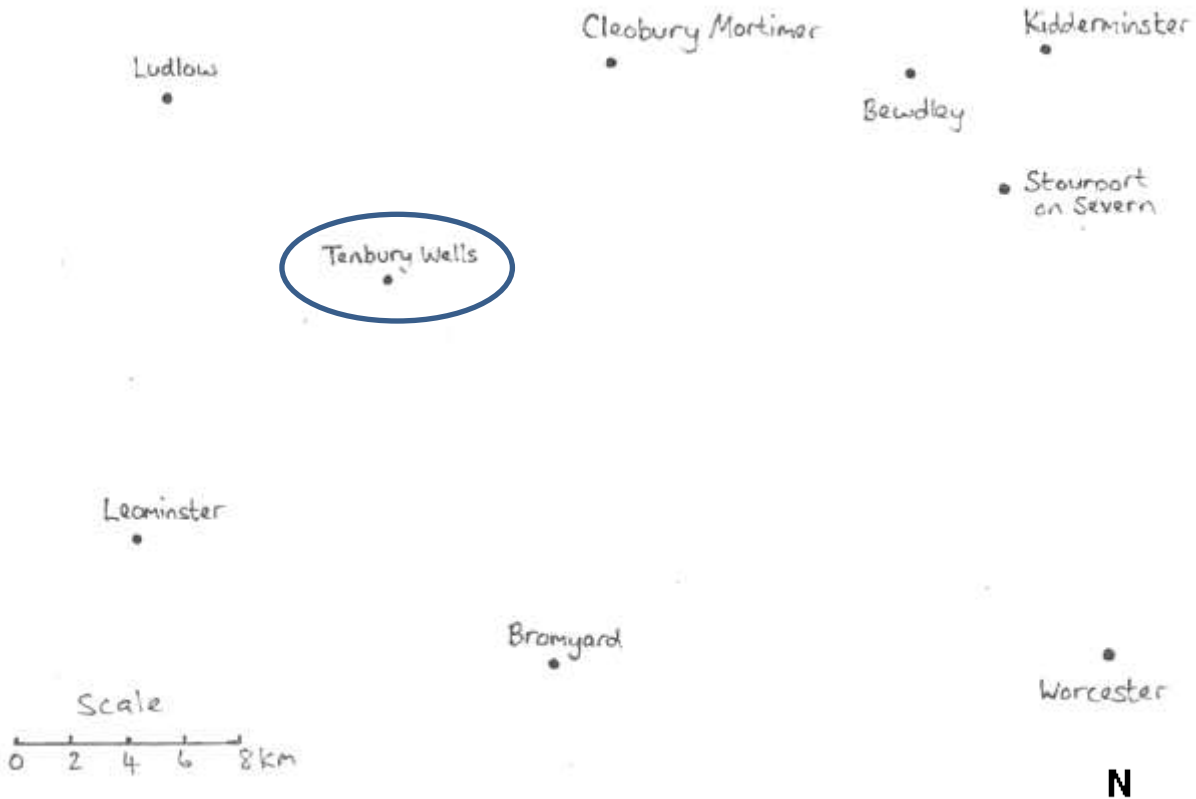

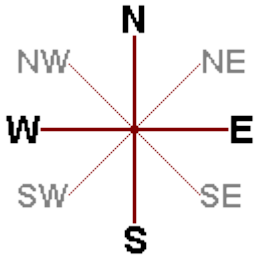

The map below shows Tenbury Wells and surrounding towns. The map has been drawn to scale.

Use the compass points to complete these sentences.

Tenbury Wells is located __north west_____of Worcester.

Tenbury Wells is located _____ of Leominster.

Tenbury Wells is located _____ of Kidderminster.

Tenbury Wells is located _____ of Ludlow.

Tenbury Wells is located _____ of Bromyard

Extension

Use the scale on the map to work out the distances.

Tenbury Wells is located _____km south west of Bewdley.

Tenbury Wells is located _____km _____ of Cleobury Mortimer.

Tenbury Wells is located_____ km _____ of Stourport on Severn

Task 3

Imagine someone has asked you this question. Describe to this person the location of the town where you go to school.

Where is Tenbury Wells?

Use as many of these words as you can:
United Kingdom, England, Wales, West Midlands, region, county, border, north, south, east, west etc. Worcester, Worcestershire, Leominster, Ludlow.

Tenbury Wells is located in_____

_____

_____

_____

_____

_____

_____

_____

_____

_____

_____

_____

Task 4

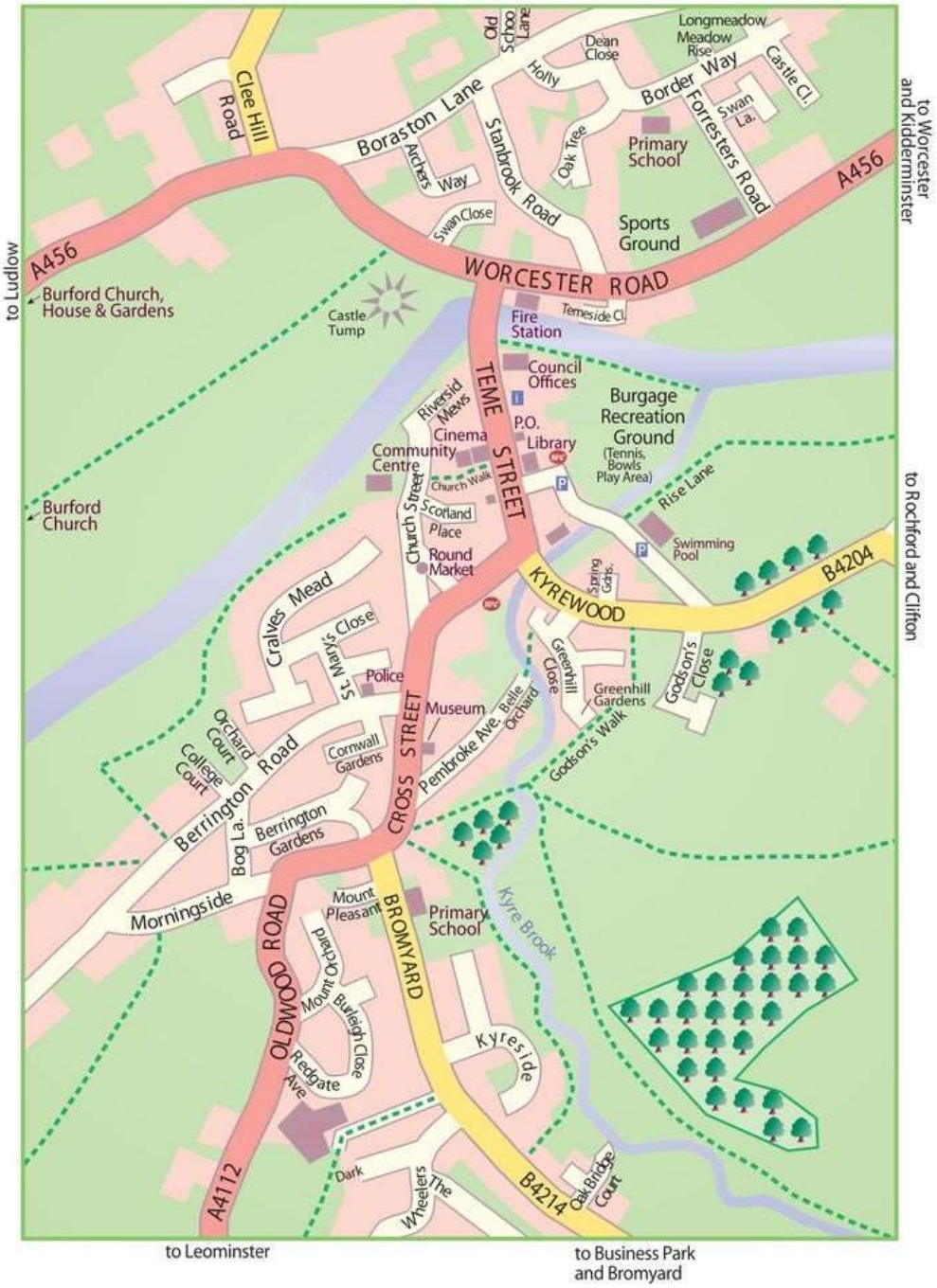

Label with arrows the following places on the map of Tenbury:

Tenbury High Ormiston Academy, Tenbury Primary School, Tenbury Hospital, River Teme, St Mary's Church, Pump Rooms, Palmer's Meadow sports ground, Kerry's food factory, Swan Garage, Teme bridge.

Task 5

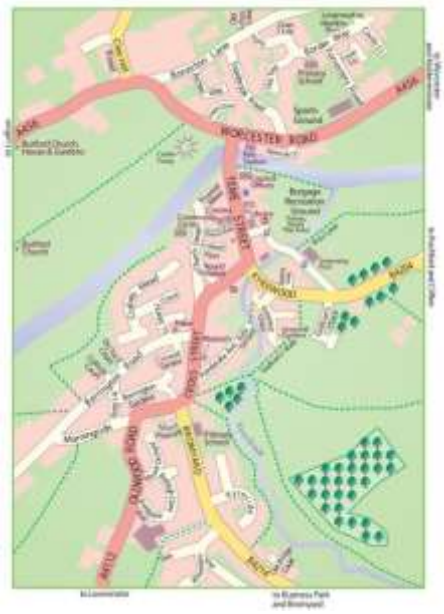

Use the map on page 6 of this booklet to complete this task.

Write a set of directions to walk from Tenbury High to the Teme Bridge. Use road names and compass directions. Include places of interest that you pass on the route.
Extension – include distances too.

*Begin at Tenbury High. walk east down the drive towards the Bromyard Road.*_____

_____

_____

_____

_____

_____

_____

_____

_____

_____

_____

_____